① Fill in the missing numbers.

(a)

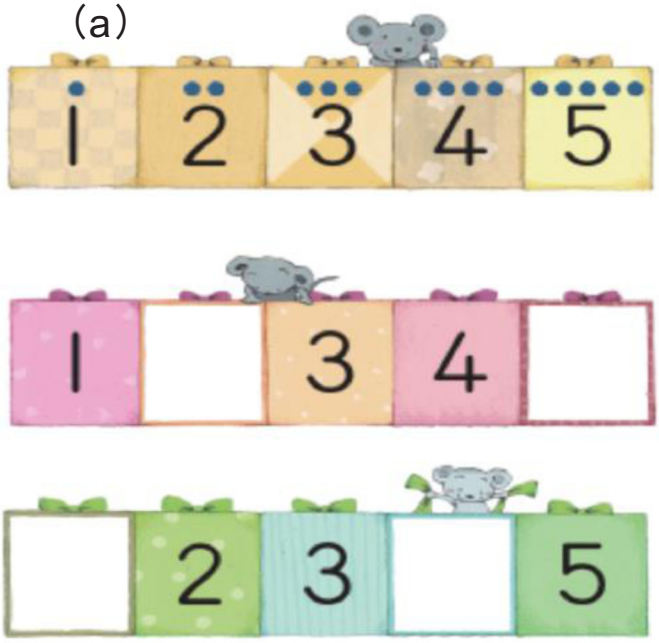

(b)

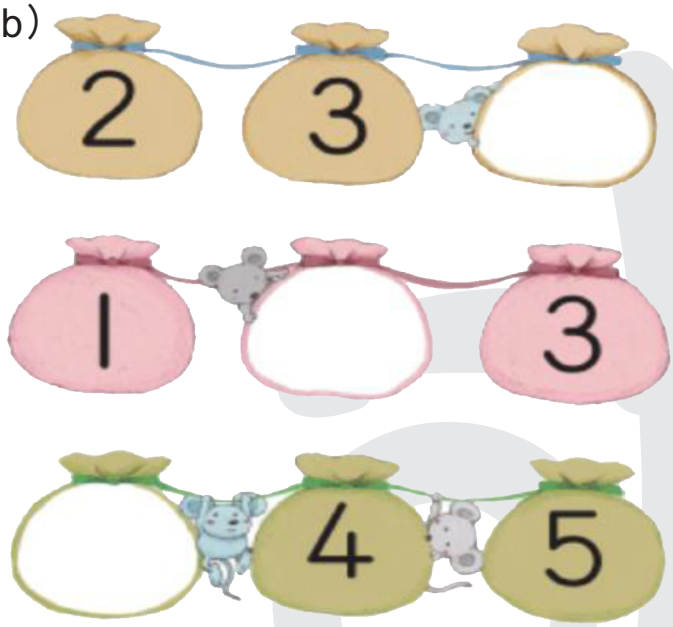

②

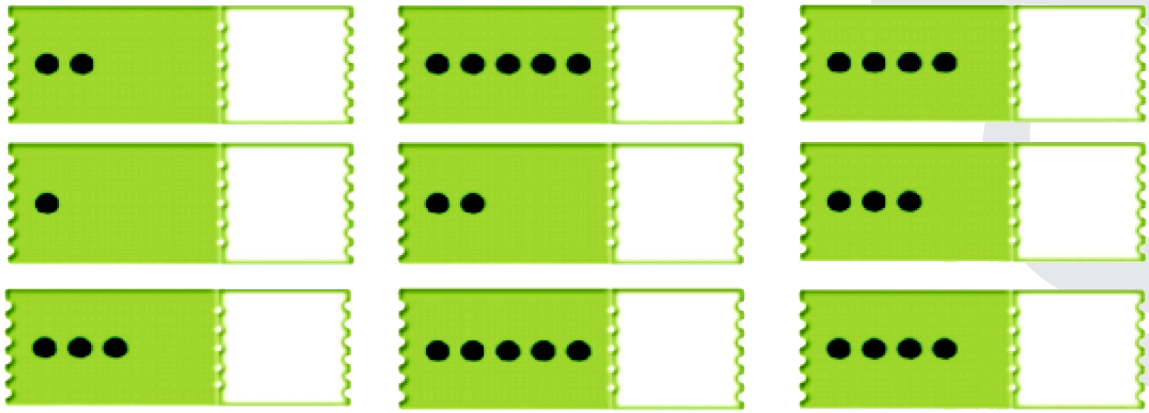

Write the correct number of dots.

③

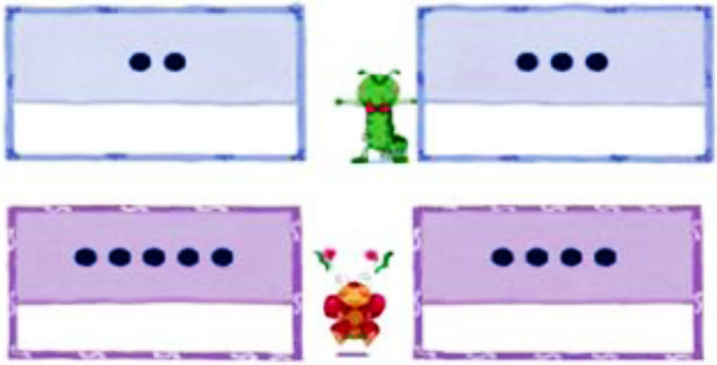

Which side has more? Put a ✔ below the side that has more.

hket.com

④ Match the dots from left to right so that the pictures added up to 5.

(a)

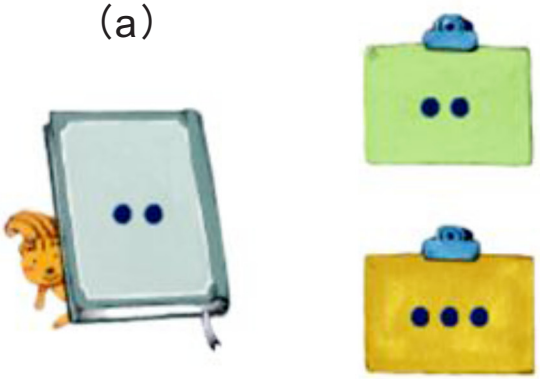

(b)

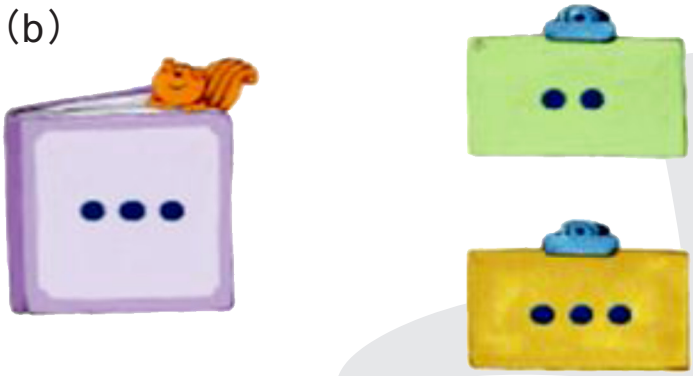

⑤

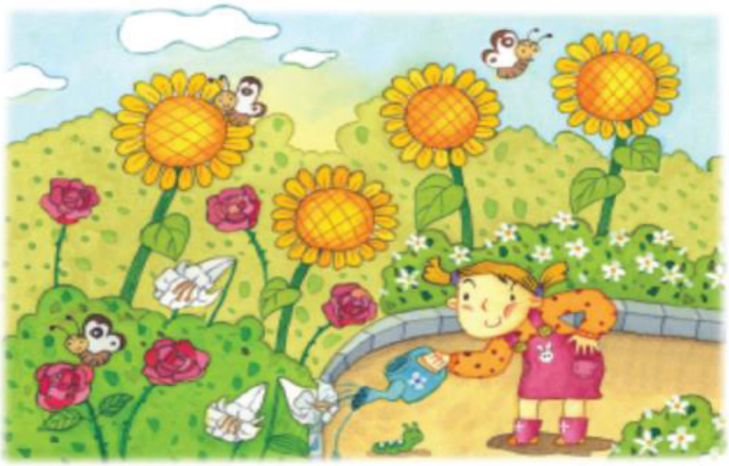

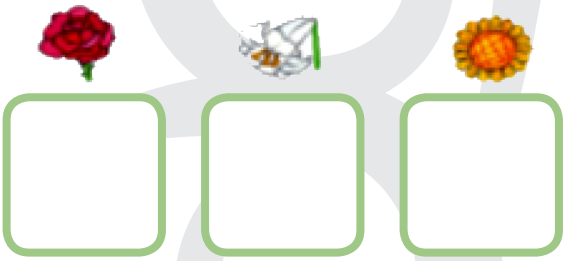

Count the number of each flower and write the correct numbers in the boxes.

⑥

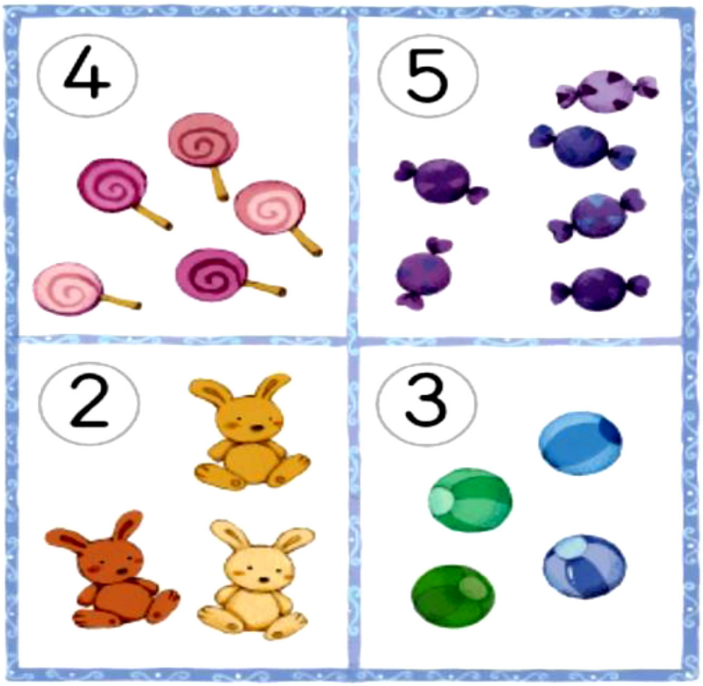

Look at the number in each circle, and then circle that many objects.

hket.com

⑦ Circle the object that completes the pattern.

(a)

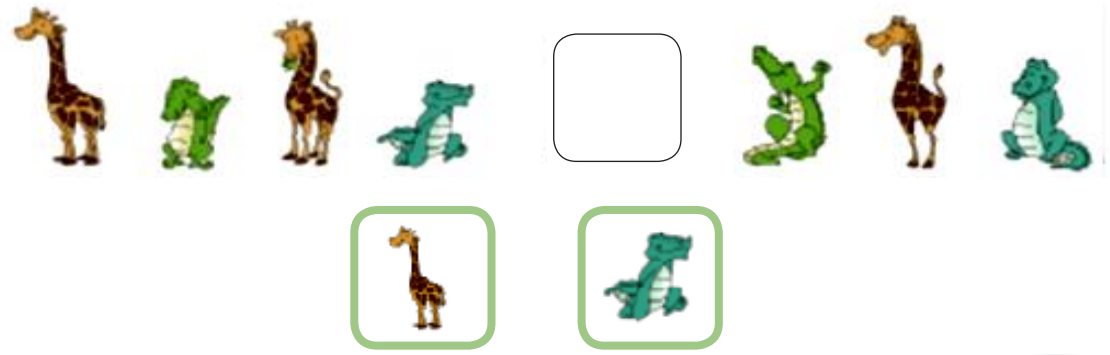

(b)

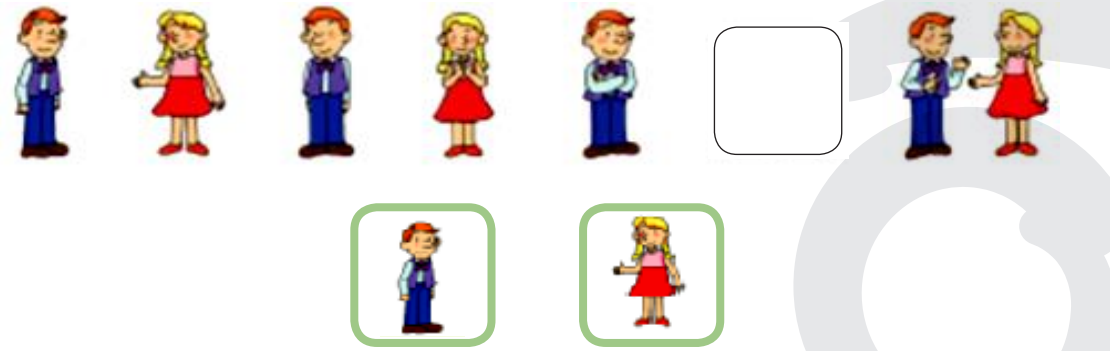

(c)

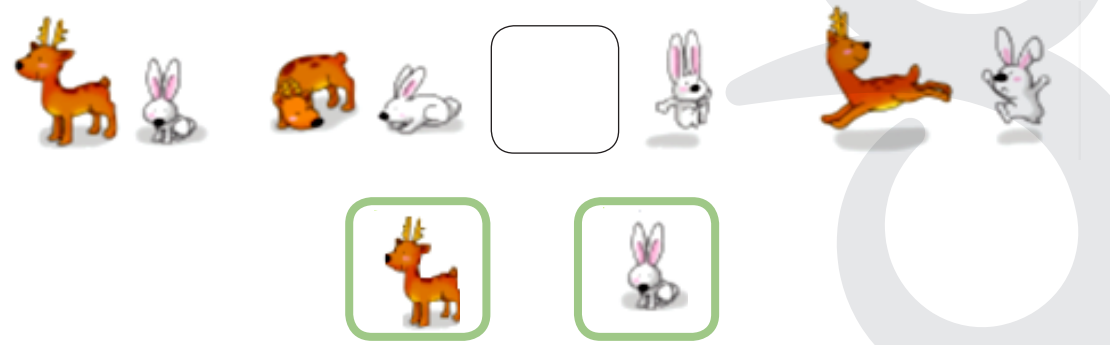

(d)

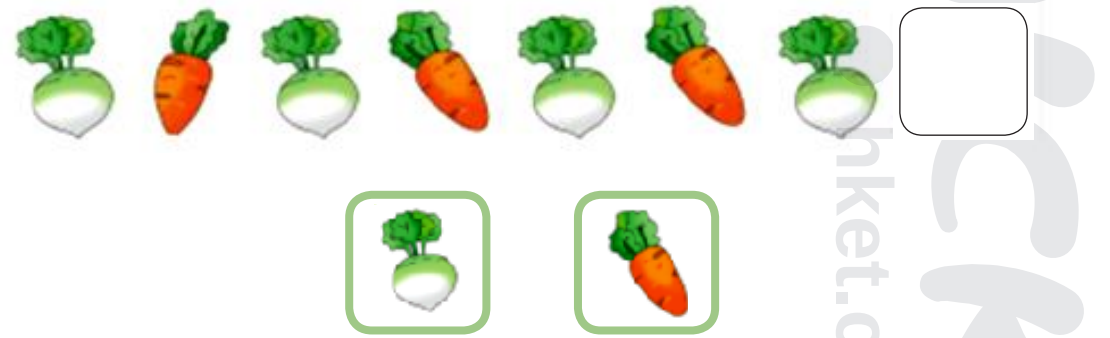

(e)

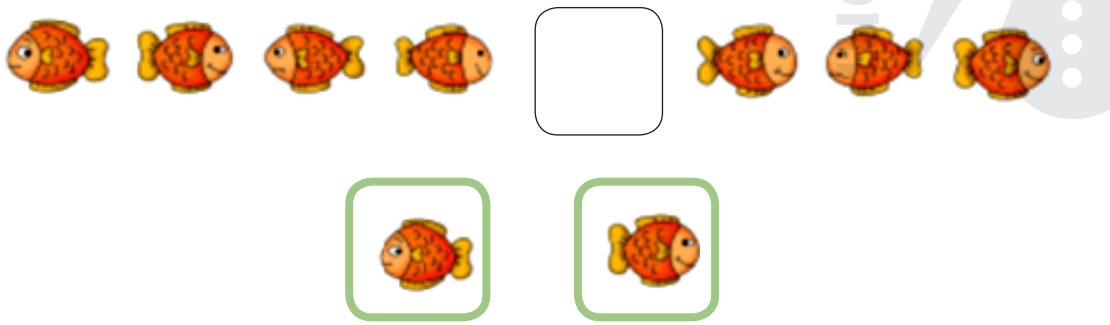

TopPick hket.com

⑧

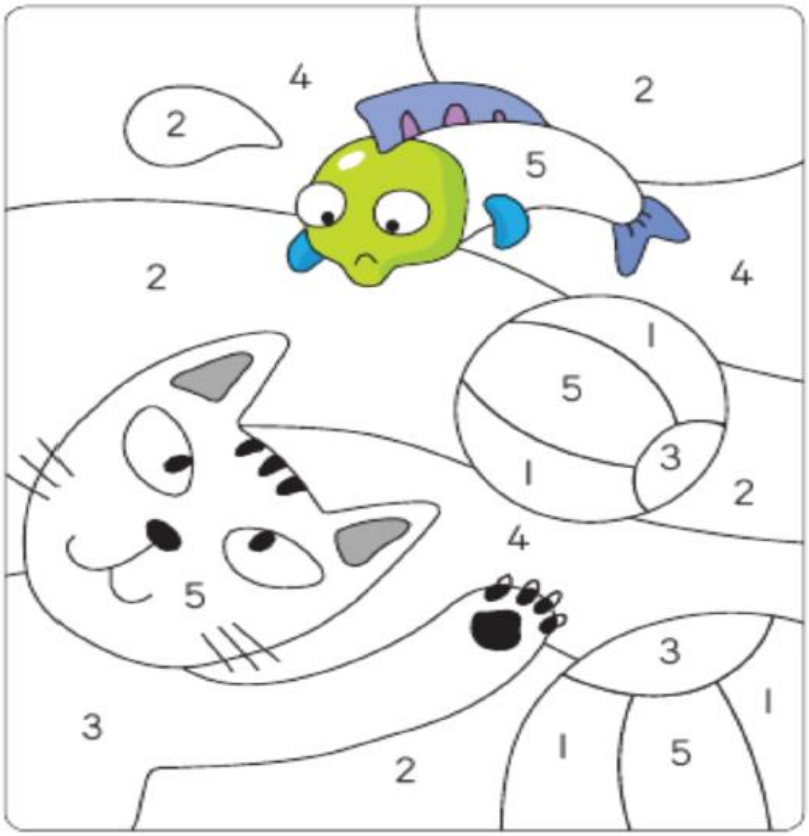

Color spaces numbered 1 in orange, 2 in blue, 3 in red, 4 in green, and 5 in yellow.

⑨

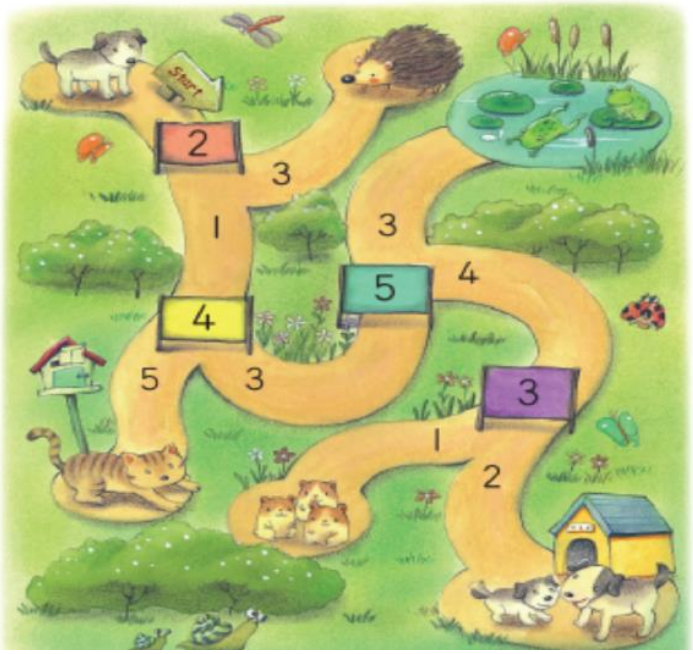

Follow the path that passed through the number that is one less than the number in the box.

* 答案請掃描 QR code。
* 版權歸 TOPick 及 Eye Level 所有。