① Count the objects and circle the correct number.

(a)

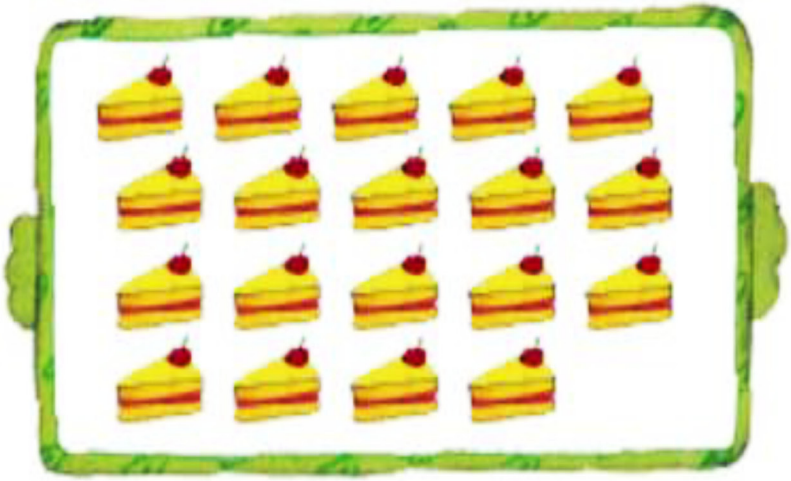

17 18 19 20

(b)

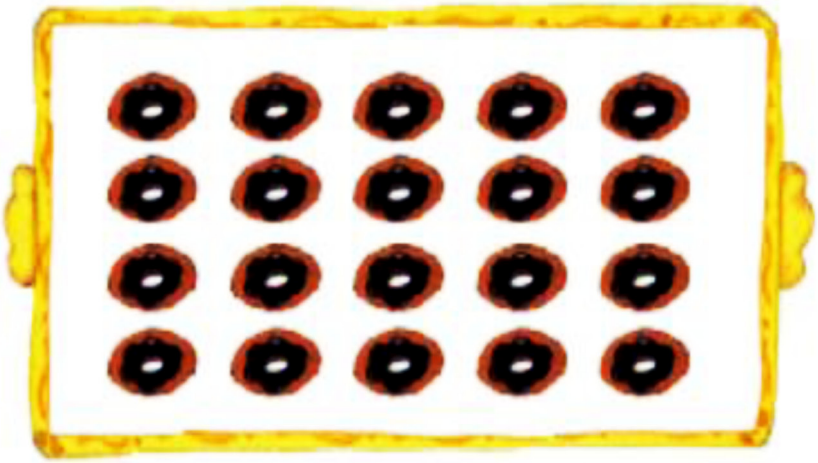

17 18 19 20

②

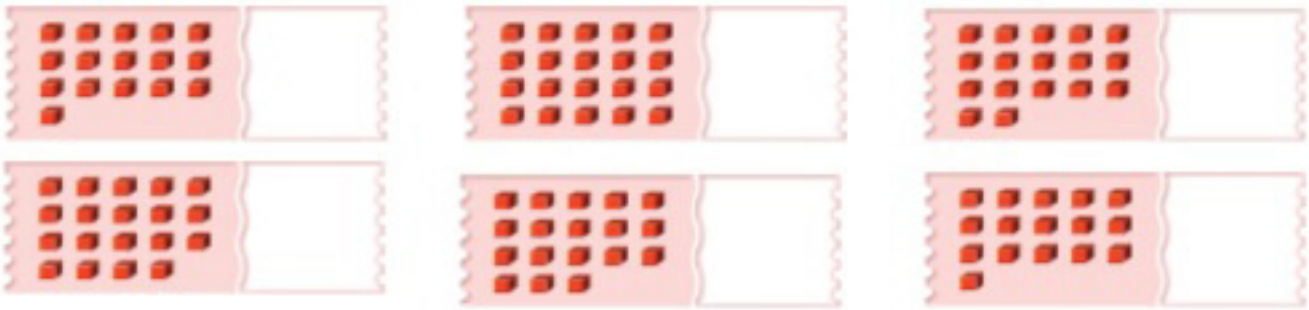

Write the correct number of objects.

③

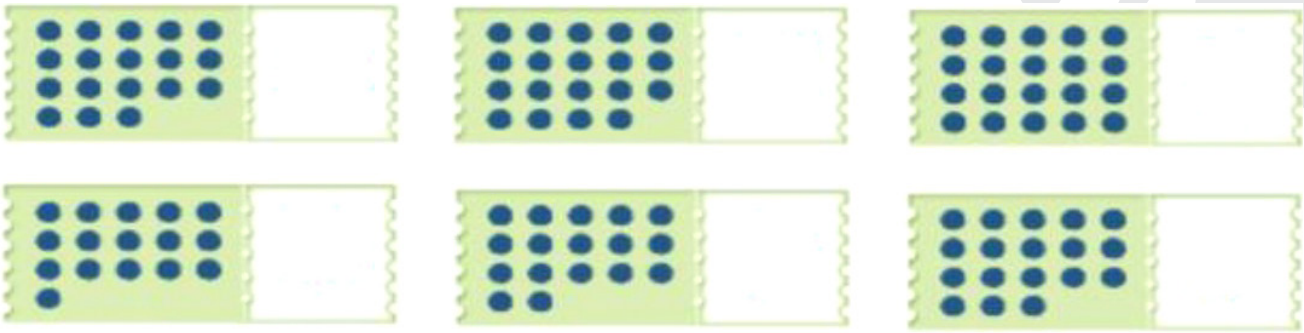

Write the correct number of dots.

④ Fill in the missing numbers.

16	17	18	19	

⑤

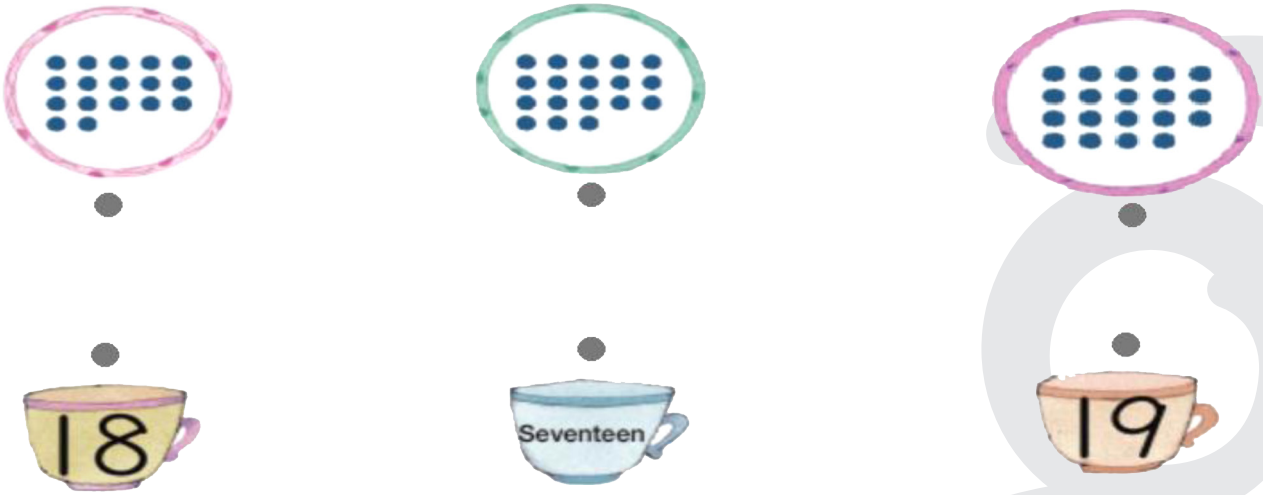

Draw a line from each picture to the number it matches.

⑥

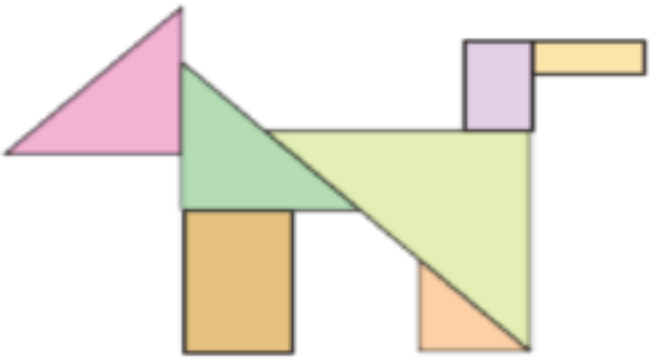

How many rectangles are there in the figure below?

Rectangles _____

⑦

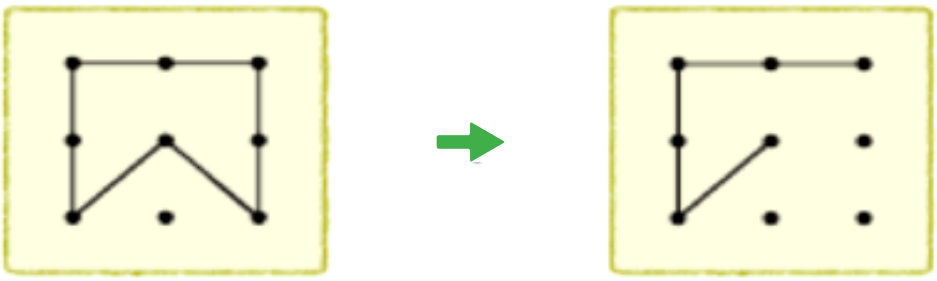

Complete the figure on the right to make it match the one on the left.

hket.com

⑧ Circle the object that completes the pattern.

(a)

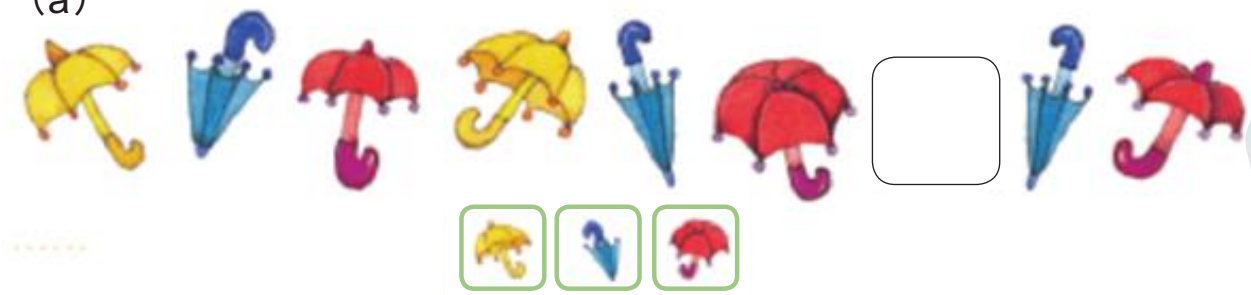

(b)

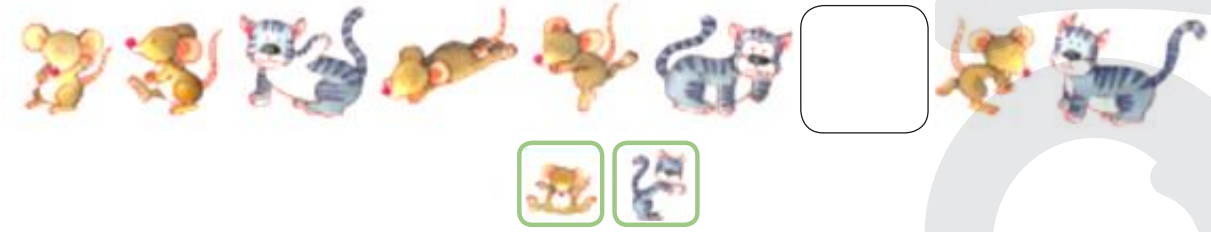

(c)

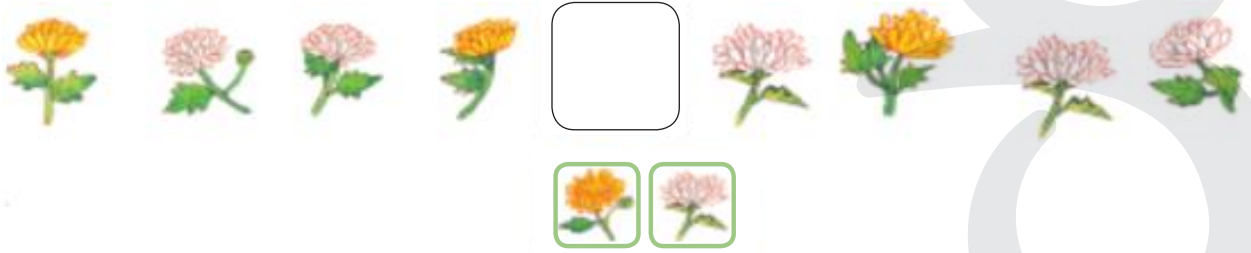

(d)

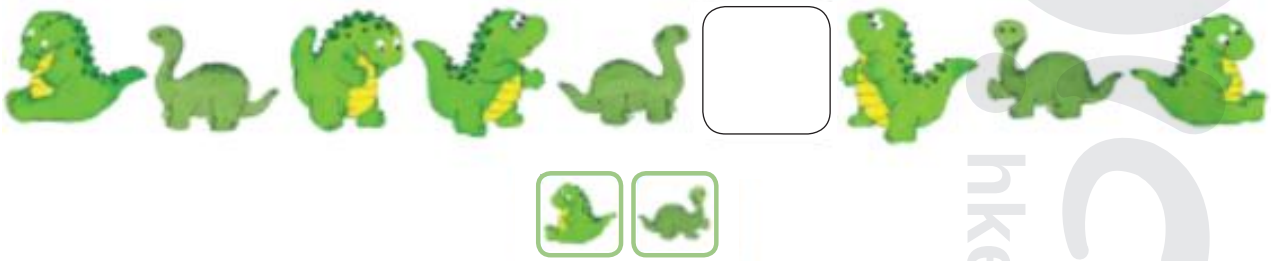

(e)

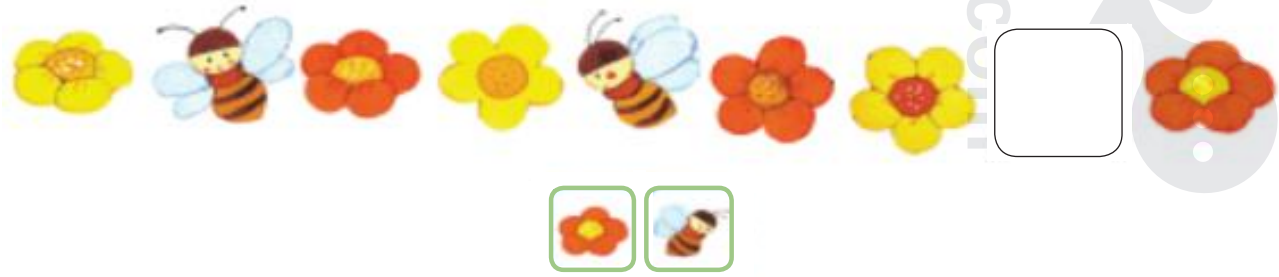

TopicK hket.com

⑨

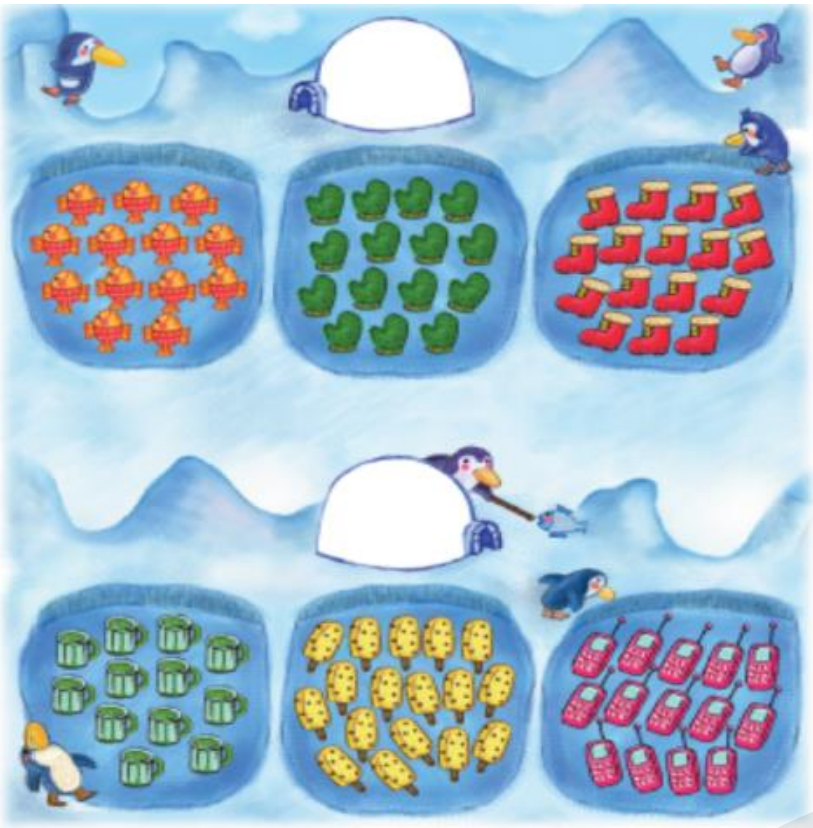

Count the objects and write the biggest number in each blank space.

⑩

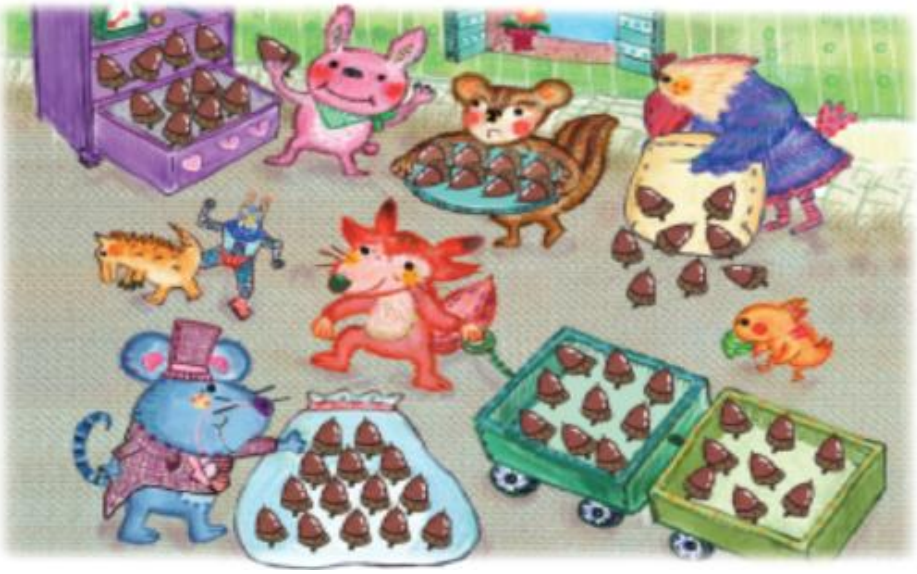

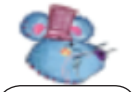

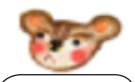

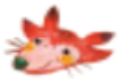

Count the number of acorns each animal has and write the correct number in each box.

* 答案請掃描 QR code。
* 版權歸 TOPick 及 Eye Level 所有。