① Circle the object that completes the pattern.

(a)

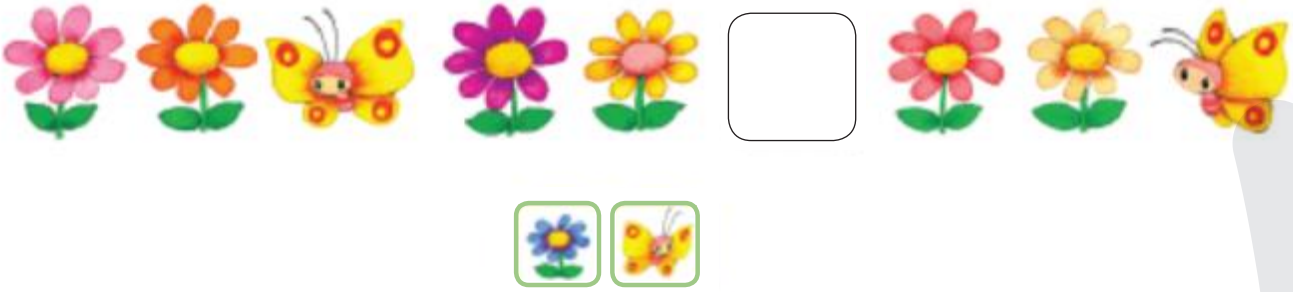

(b)

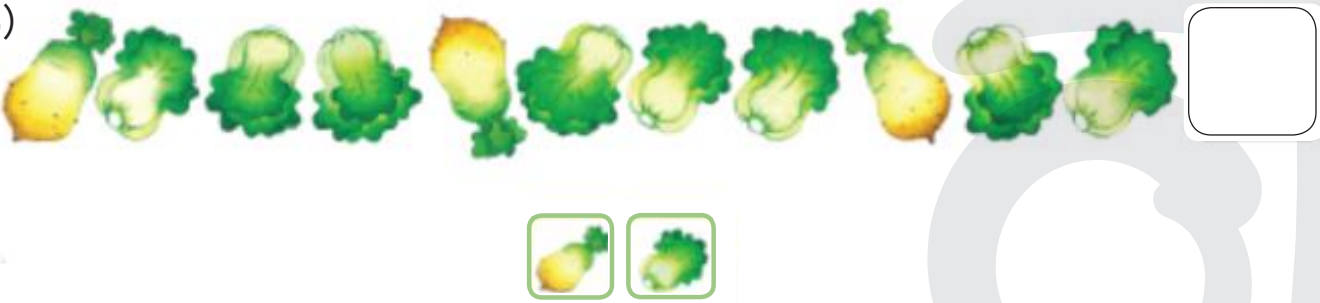

(c)

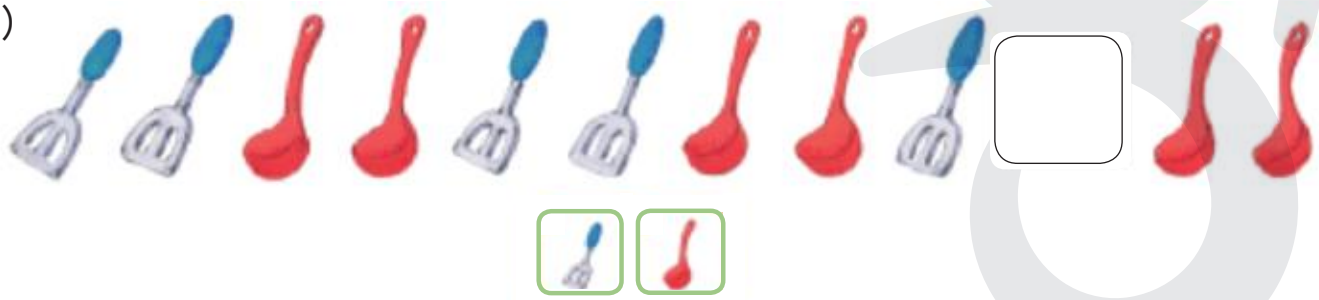

(d)

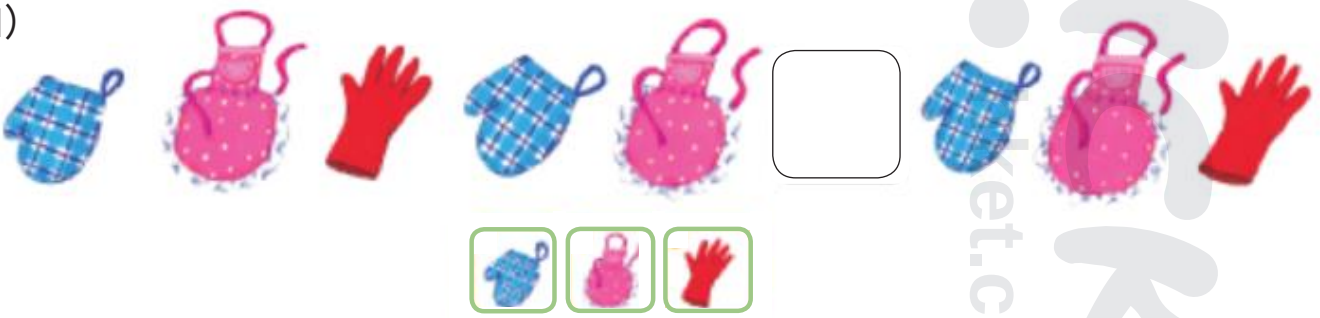

(e)

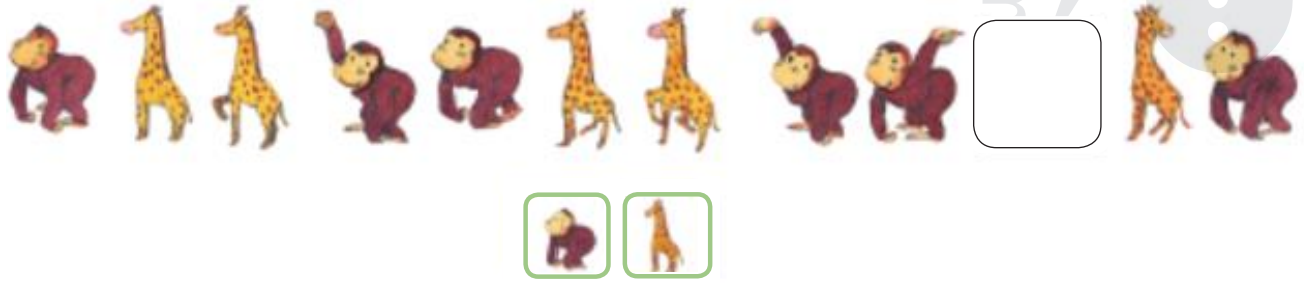

hket.com

② Add.

(a)

$$\begin{array}{r} 15 \\ +\ \ 1 \\ \hline \square \end{array}$$

(b)

$$\begin{array}{r} 25 \\ +\ \ 2 \\ \hline \square \end{array}$$

(c) 24 + 1 = ☐

(d) 25 + 1 = ☐

③ Count on the find the sum.

(a)

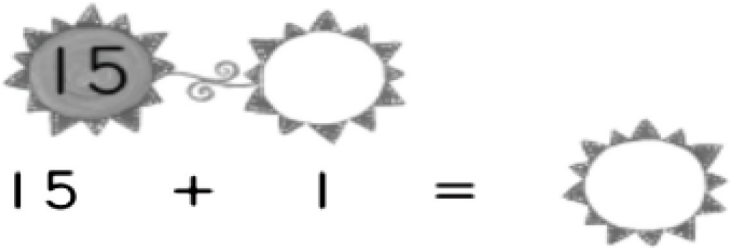

15 + 1 =

(b)

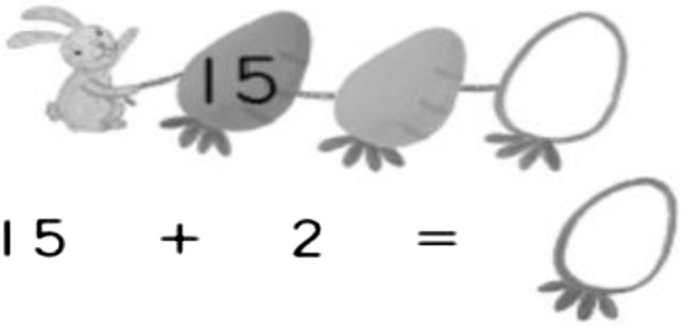

15 + 2 =

(c)

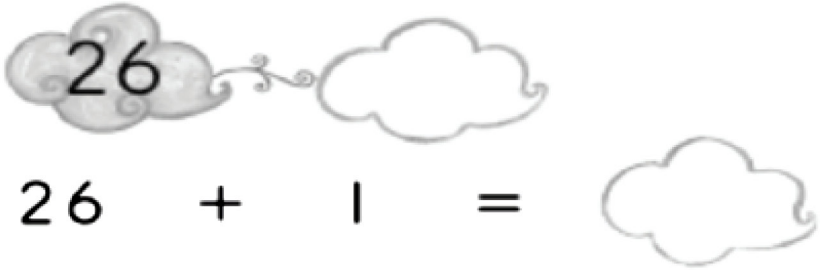

26 + 1 =

(d)

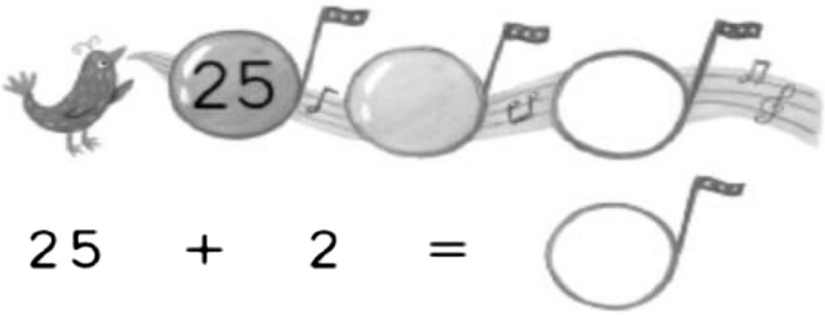

25 + 2 =

Topick hket.com

④

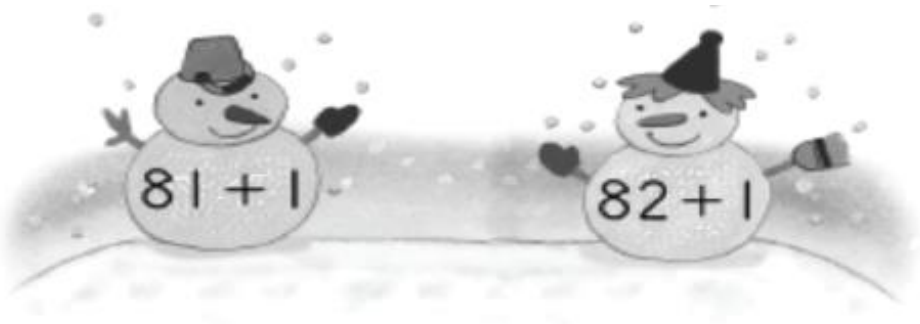

Find the sums and circle the bigger one.

_____ _____

⑤

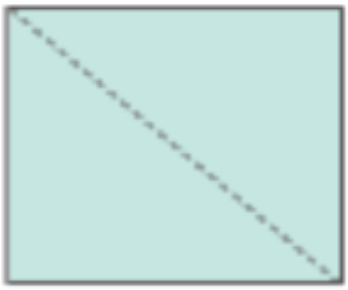

How many triangles will be made when the dotted line is cut?

Triangles _____

⑥

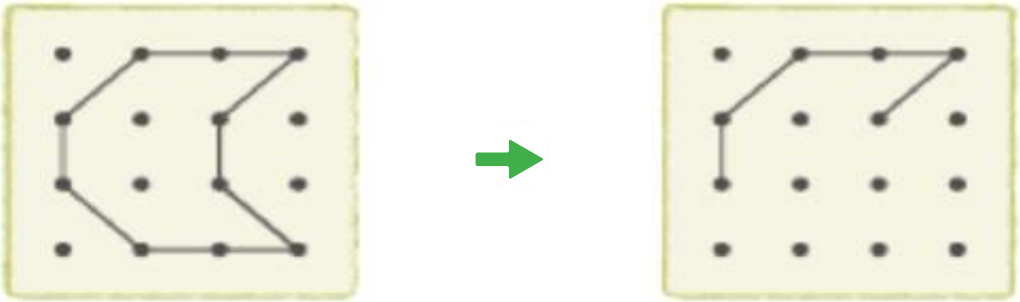

Complete the figure on the right to make it match the one on the left.

⑦ Circle the shape that completes the pattern.

(a)

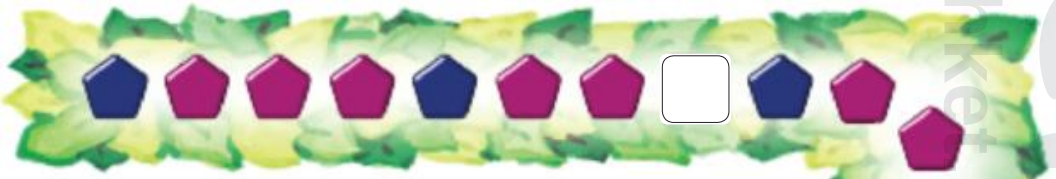

(b)

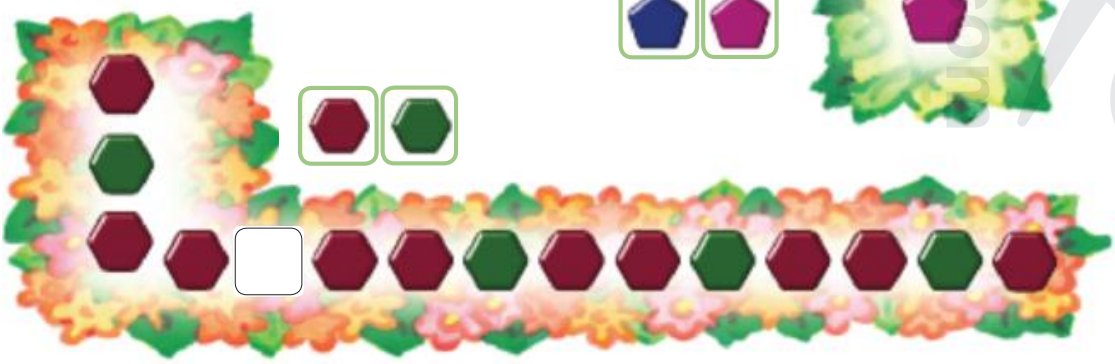

⑧ Write the correct sum in each box.

a)

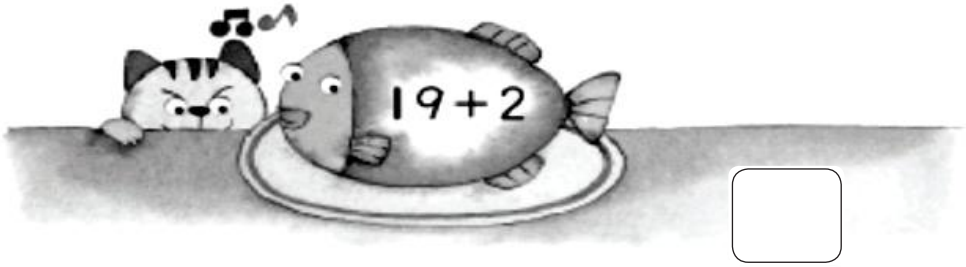

b)

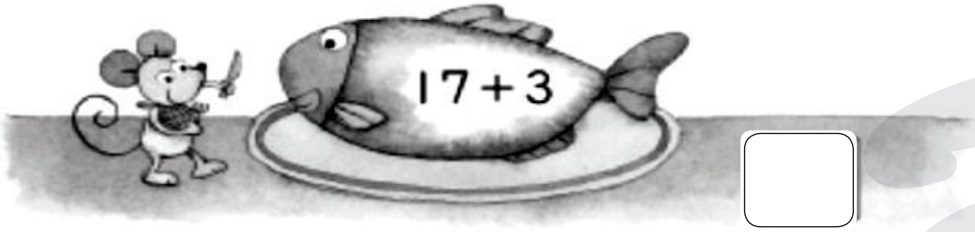

c)

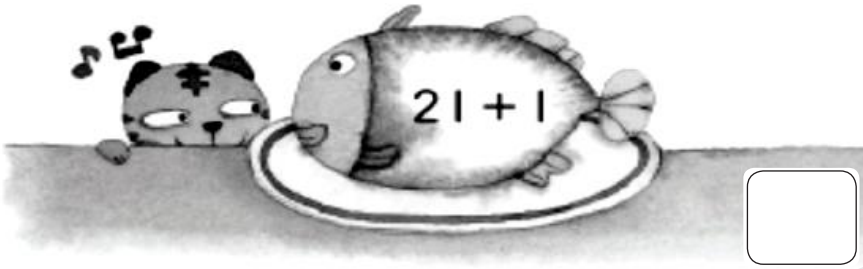

⑨

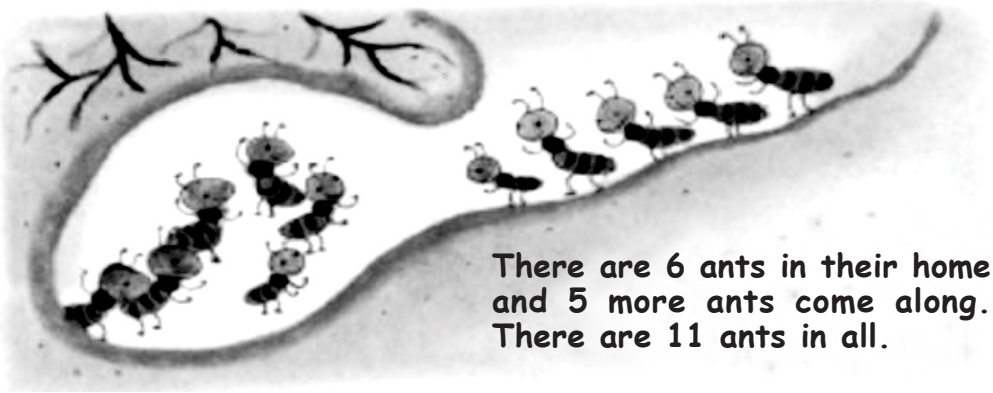

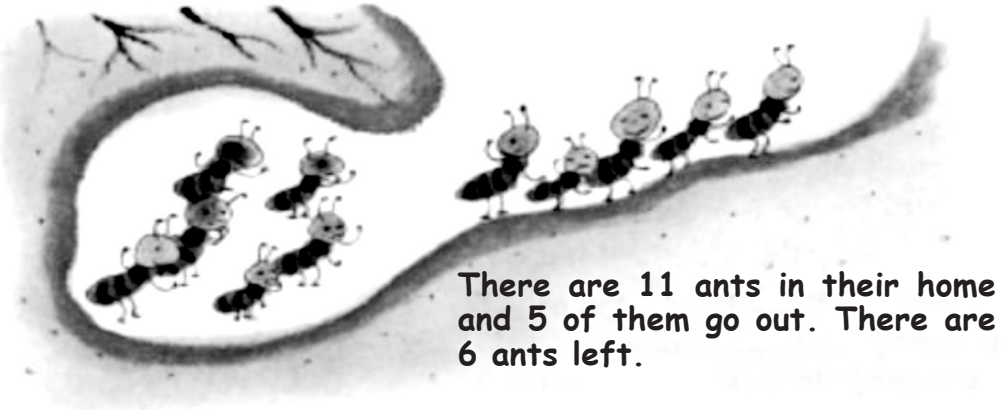

Put a ✔ below the picture that shows addition.

hket.com

* 答案請掃描 QR code。
* 版權歸 TOPick 及 Eye Level 所有。