①

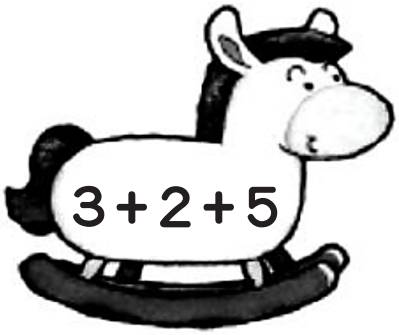

Color the ◯ with the correct sum.

◯ 9

◯ 10

◯ 11

② Complete the figure on the right to make it match the one on the left.

(a)

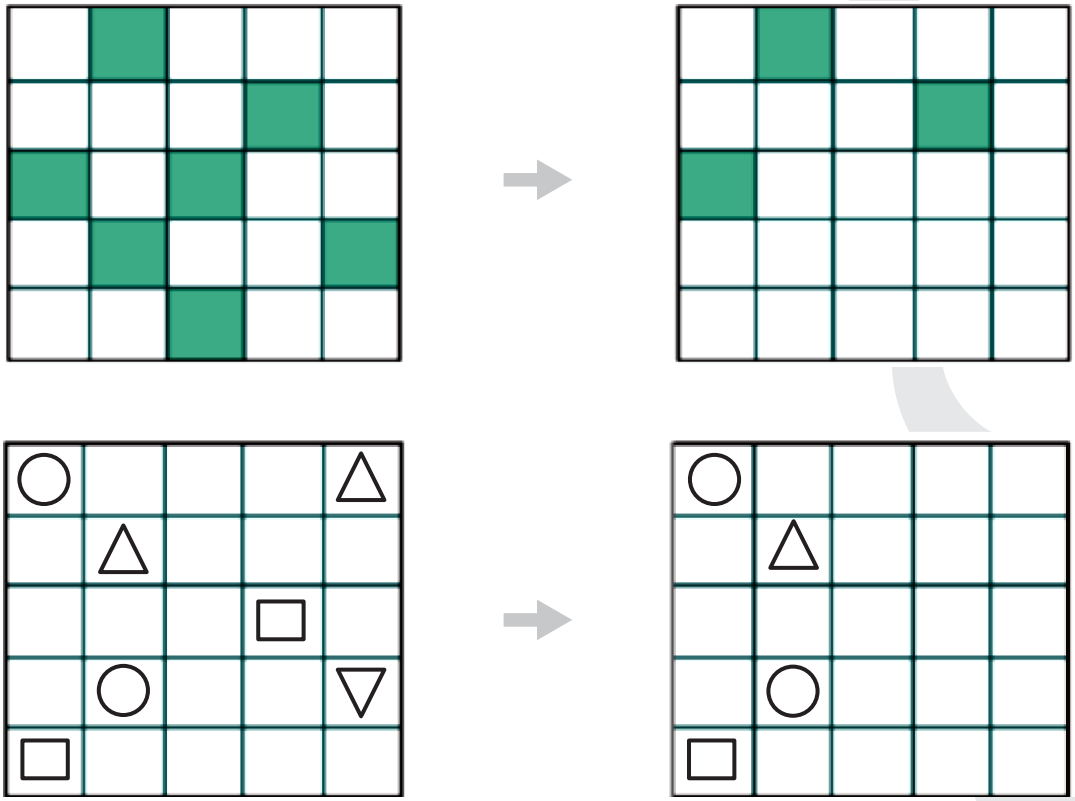

③ There are 6 buses and 4 trucks. How many vehicles are there?

Number Sentence _____

Answer _____ vehicles

④ Look at the picture and write the sum.

(a)

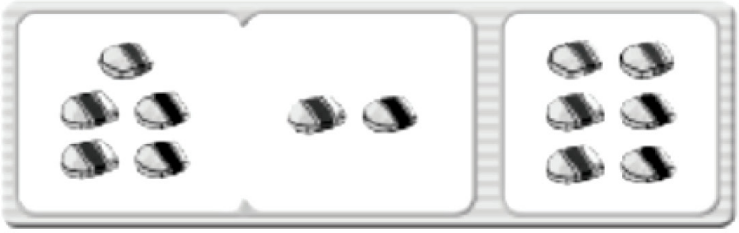

5 + 2 + 6 = 7 + 6 = ☐

(b)

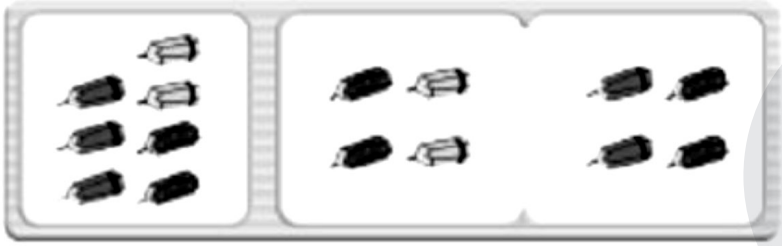

7 + 4 + 4 = 7 + 8 = ☐

(c)

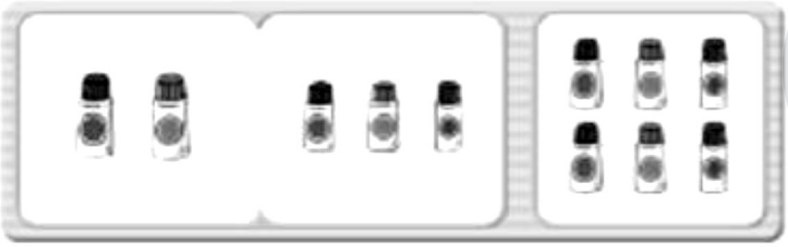

2 + 3 + 6 = 5 + 6 = ☐

(d)

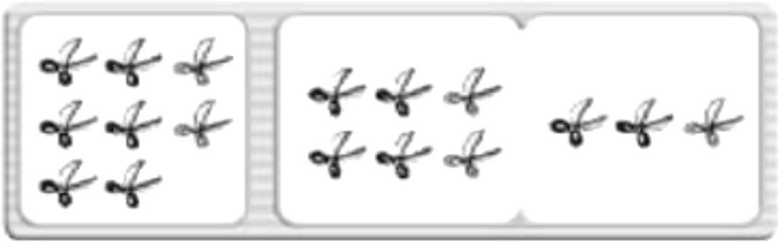

8 + 6 + 3 = 8 + 9 = ☐

hket.com

⑤

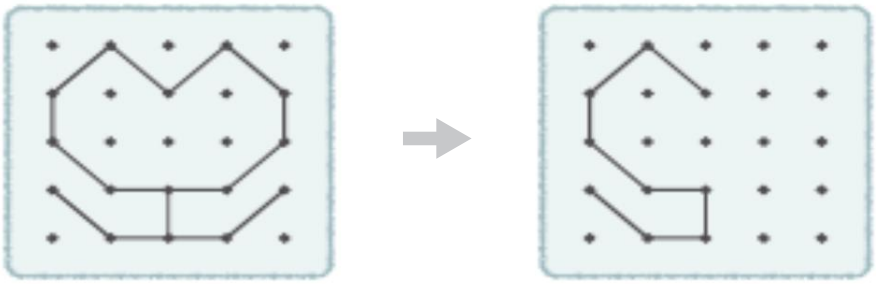

Complete the figure on the right to make it match the one on the left.

⑥ Complete the pattern by counting by 10's.

(a)

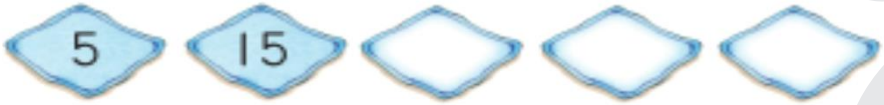

(b)

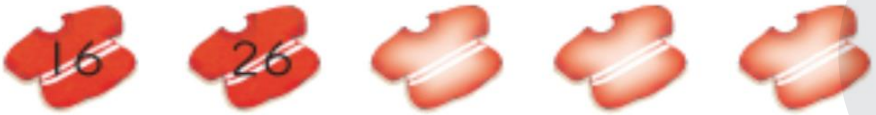

⑦ Put a ✔ in the box provided that shows addition.

(a)

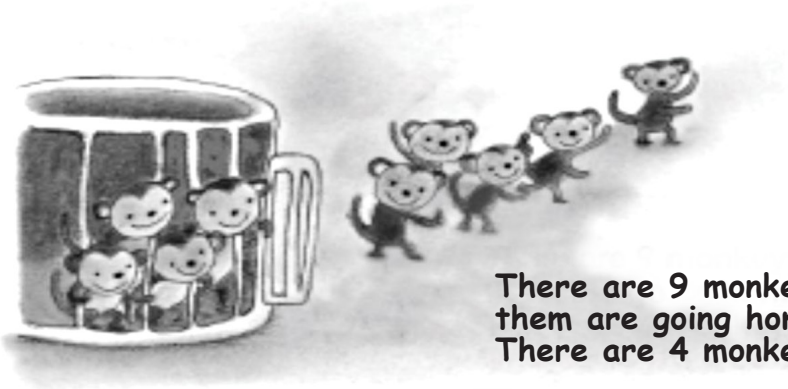

There are 9 monkeys and 5 of them are going home.
There are 4 monkeys left.

☐

(b)

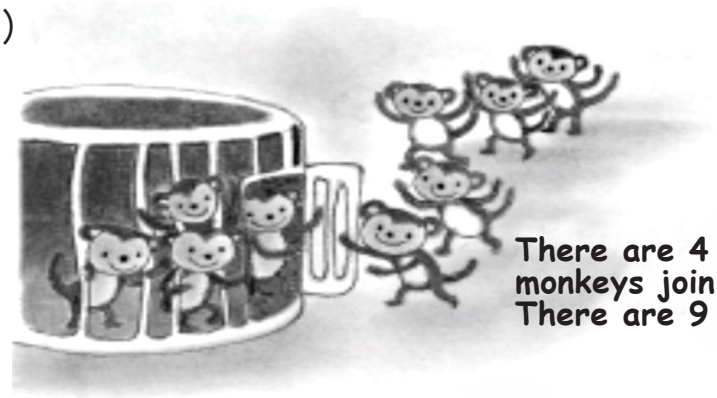

There are 4 monkeys and 5 monkeys join them.
There are 9 monkeys in all.

☐

hket.com

* 版權歸 TOPick 及 Eye Level 所有。 I am the key.

* 答案請掃描 QR code。