① Find the sum by writing the correct number in each ☐.

(a)

$$\begin{array}{r} 473 \\ +\ 383 \\ \hline \boxed{6} \\ \boxed{150} \\ \boxed{700} \\ \hline \boxed{856} \end{array}$$

(b)

$$\begin{array}{r} 574 \\ +\ 263 \\ \hline \boxed{} \\ \boxed{} \\ \boxed{} \\ \hline \boxed{} \end{array}$$

② Find the sum by writing the correct number in each ☐.

(a)

$$\begin{array}{r} 153 \\ +\ 195 \\ \hline \boxed{8} \end{array} \rightarrow \begin{array}{r} 153 \\ +\ 195 \\ \hline \boxed{4}8 \end{array} \rightarrow \begin{array}{r} 153 \\ +\ 195 \\ \hline \boxed{3}48 \end{array}$$

(b)

$$\begin{array}{r} 265 \\ +\ 271 \\ \hline \boxed{} \end{array} \rightarrow \begin{array}{r} 265 \\ +\ 271 \\ \hline \boxed{}6 \end{array} \rightarrow \begin{array}{r} 265 \\ +\ 271 \\ \hline \boxed{}36 \end{array}$$

③

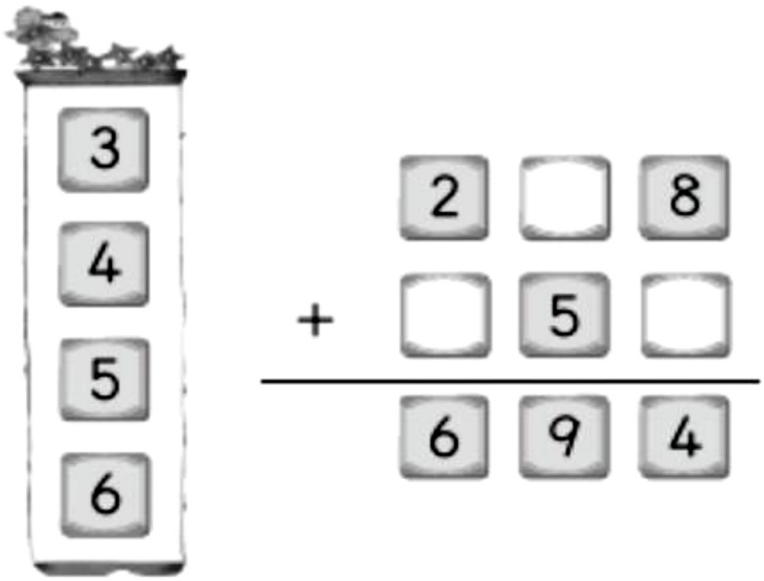

Choose the number cards and use them to complete the addition problem.

hket.com

④ Mindy's grandfather's farm has 438 chickens and 254 chicks. How many chickens and chicks are there in all?

Number Sentence _____

Answer _____ chickens and chicks

⑤

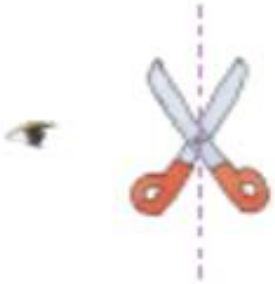

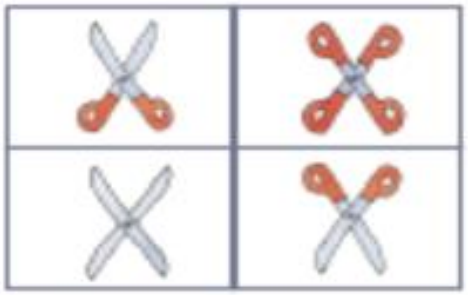

Circle the image you would see if a mirror were placed on the dotted line.

⑥

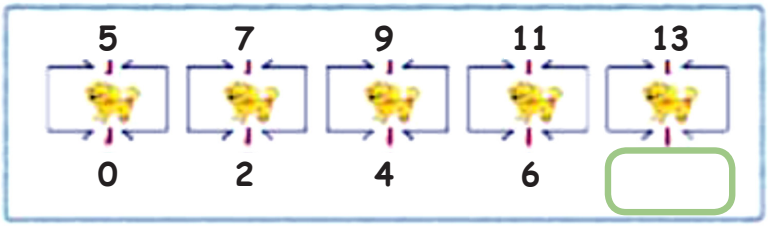

Find the pattern of the paired numbers. Follow the pattern and write the correct number in the blank space.

⑦ Write the number of the figure that completes the pattern.

(a)

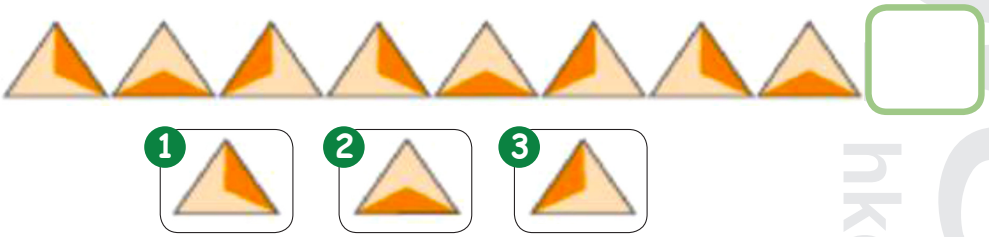

(b)

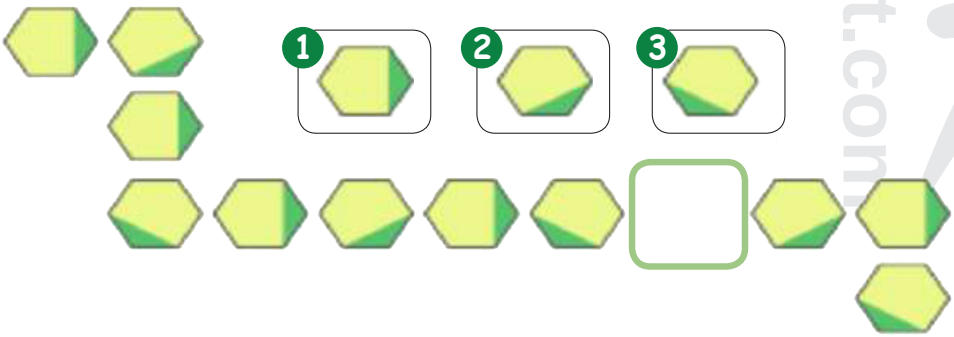

* 版權歸 TOPick 及 Eye Level 所有。
I am the key.

* 答案請掃描 QR code。