① Draw the missing lines on the right to make the figure match the one on the left.

(a)

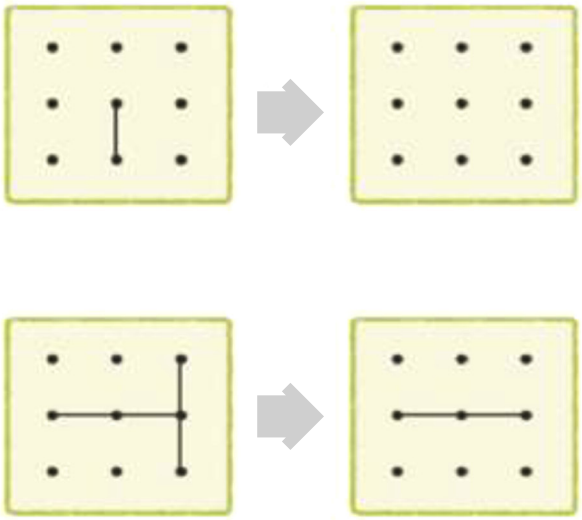

(b)

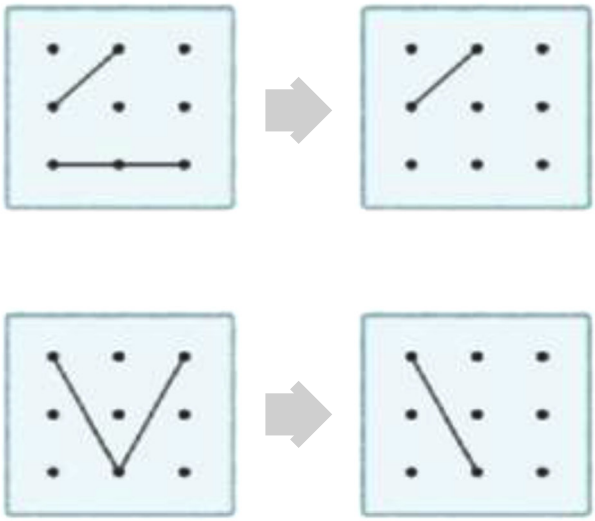

②

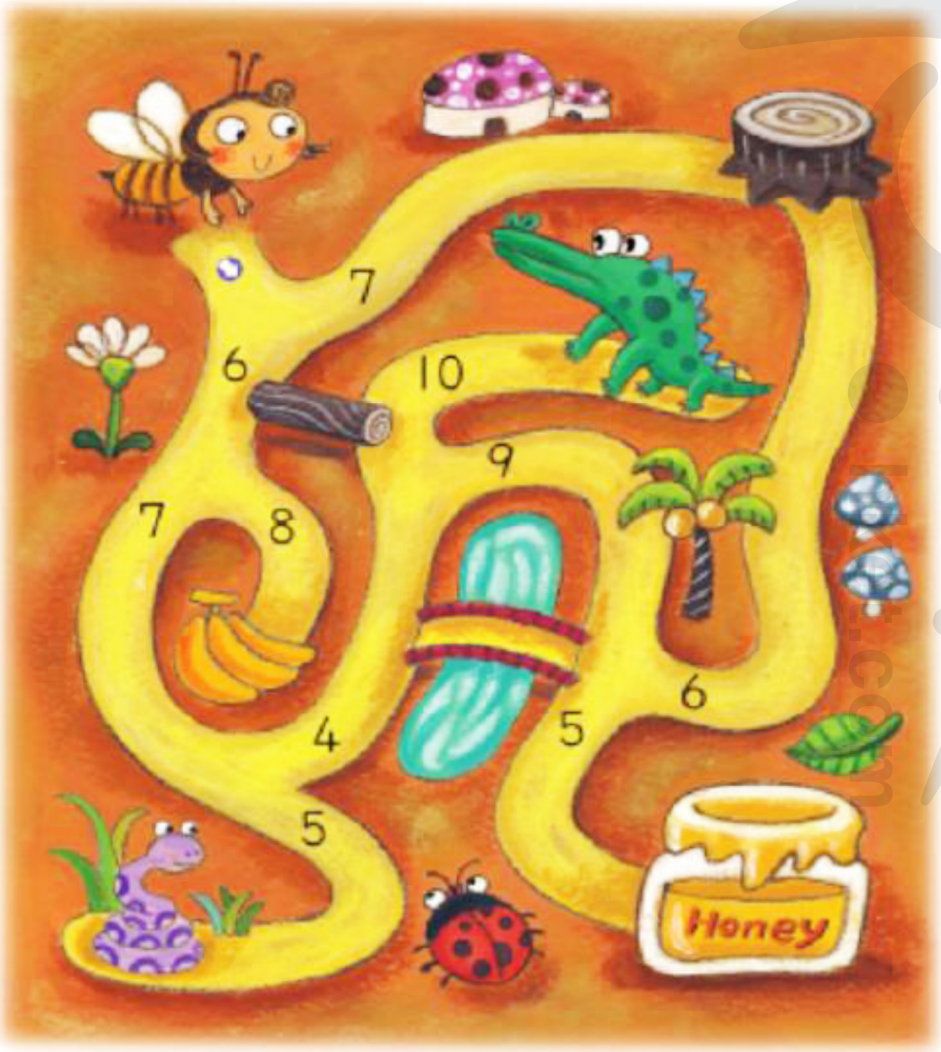

Follow the path that passes through the smaller number of each pair.

③ Count the number of each object and write the correct numbers in the boxes.

(a)

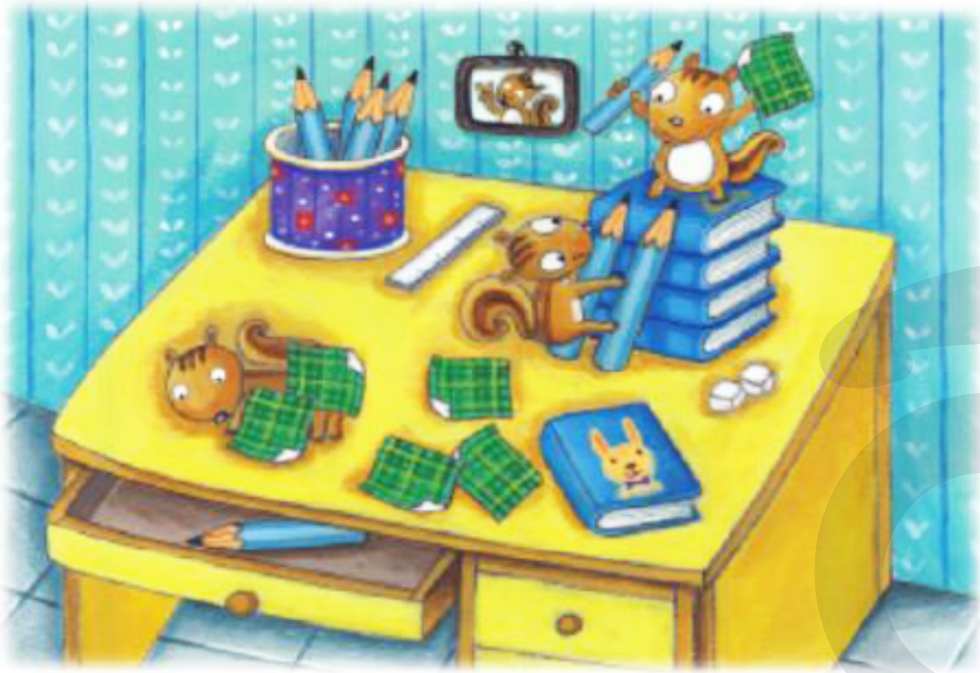

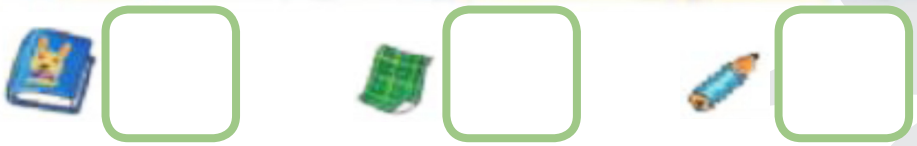

(b)

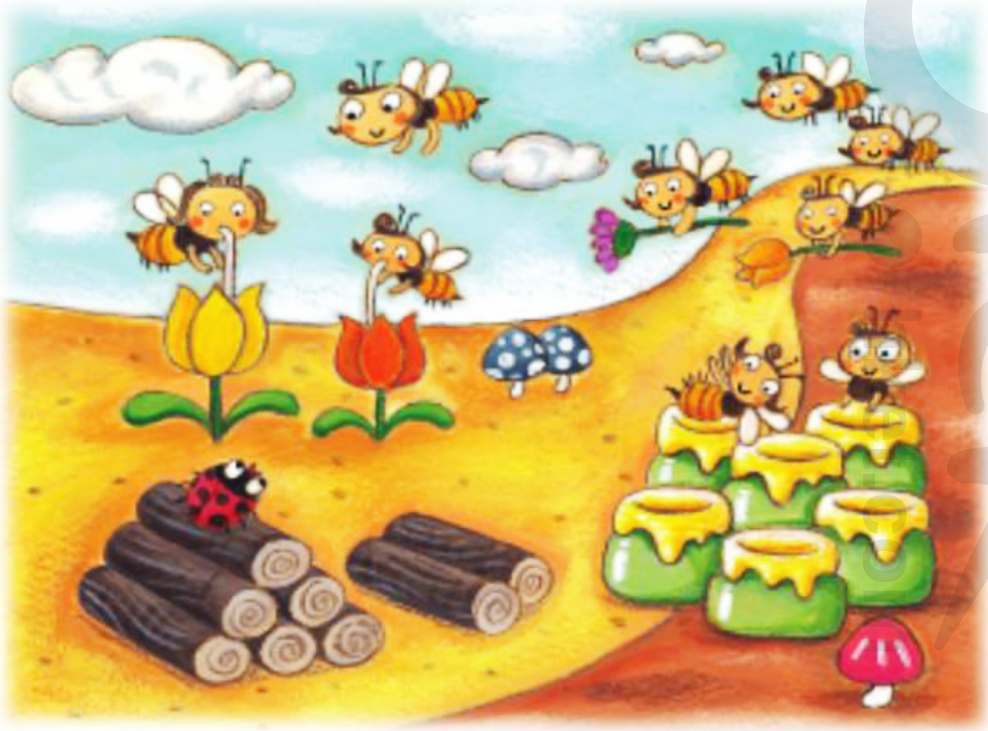

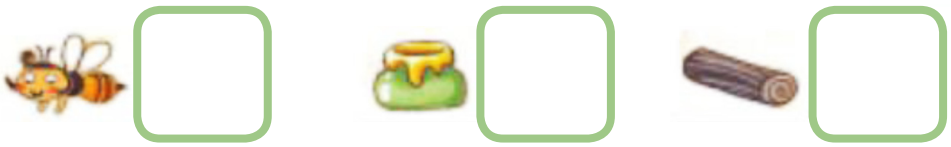

④

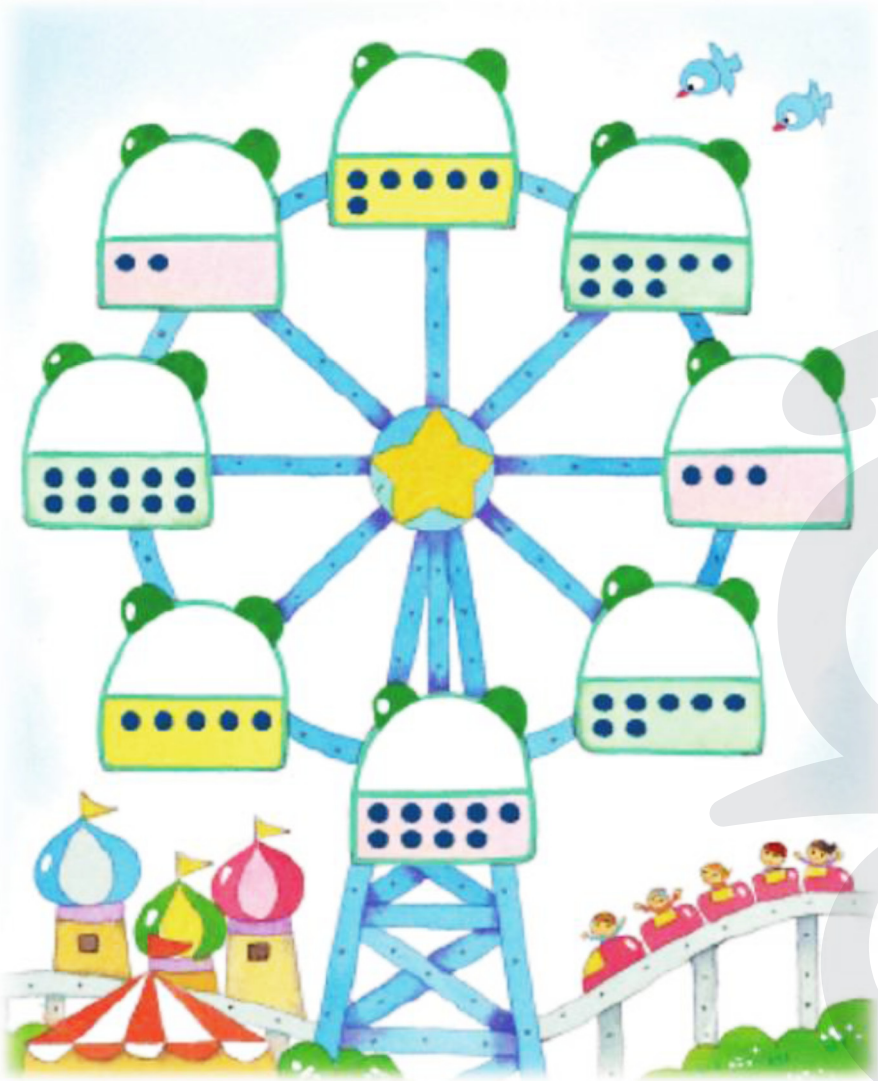

Write the correct numbers in the blank spaces.

⑤

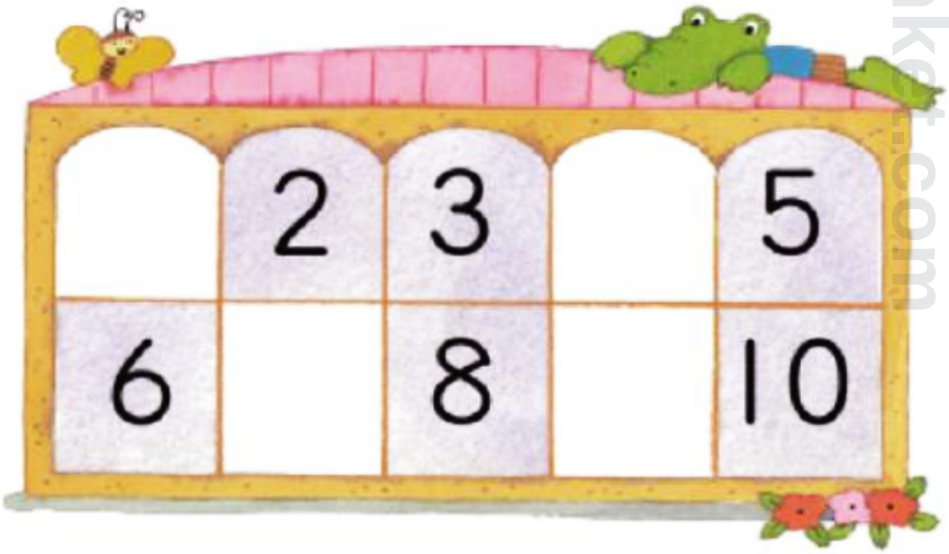

Fill in the missing numbers.

hket.com

⑥ Which side has more dots? Put a ✔ below the side that has more.

(a)

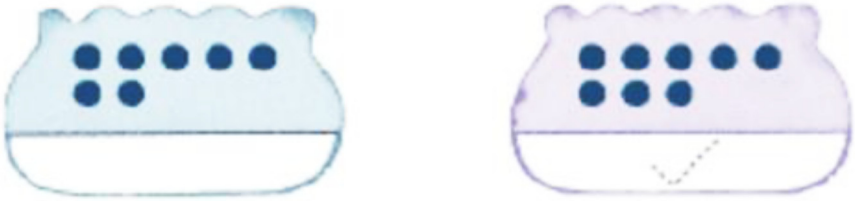

(b)

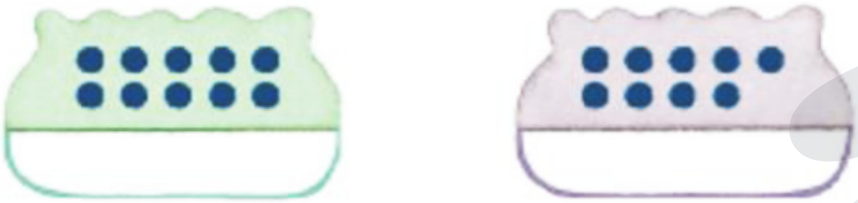

⑦ Write the correct number. Then put a ✔ below the side that has fewer.

(a)

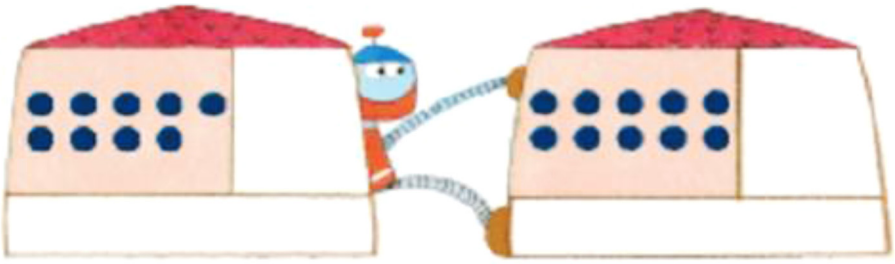

(b)

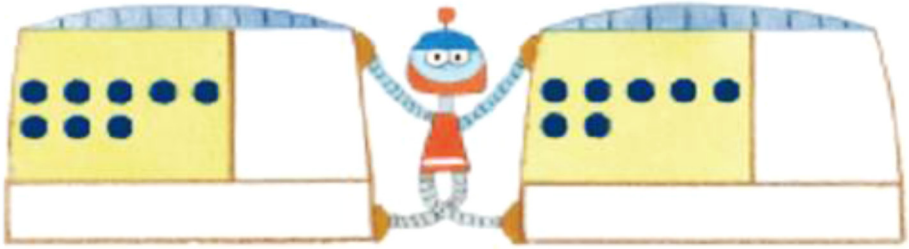

⑧

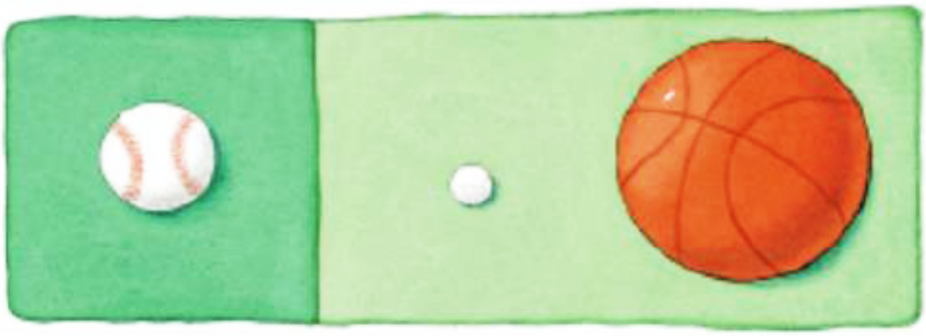

Circle the ball on the right that is bigger than the one on the left.

* 版權歸 TOPick 及 Eye Level 所有。
I am the key.

* 答案請掃描 QR code。