① Add.

(a) 183 + 795 =

(b) 283 + 685 =

② Add.

(a)

$$\begin{array}{r} 5 \\ 4 \\ +\ \ 5 \\ \hline \square \end{array}$$

(b)

$$\begin{array}{r} 8 \\ 1 \\ +\ \ 1 \\ \hline \square \end{array}$$

③ Find the sum by writing the correct number in each □.

(a)

$$\begin{array}{r} 865 \\ +\ \ 67 \\ \hline \square\ 12 \\ \square\ 120 \\ \square\ 800 \\ \hline \square\ 932 \end{array}$$

(b)

$$\begin{array}{r} 529 \\ +\ \ 96 \\ \hline \square \\ \square \\ \square \\ \hline \square \end{array}$$

④ Joseph's grandfather's orchard has 242 apples and 95 pears. How many apples and pears are there in all?

Number Sentence _____

Answer _____ apples and pears

⑤ Write the total number of dots in the ☐.

(a)

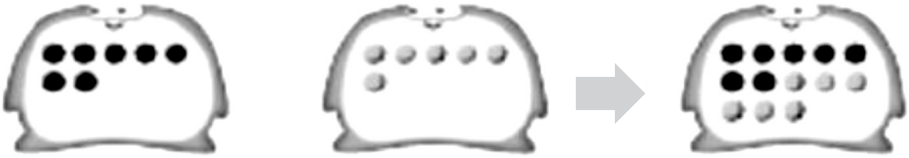

7 + 6 = ☐

(b)

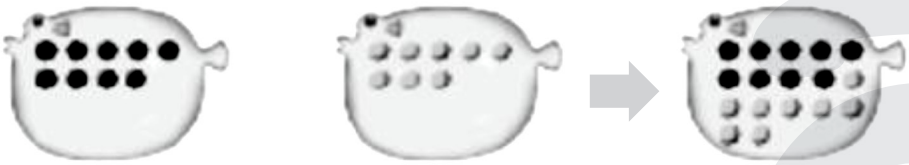

9 + 8 = ☐

⑥

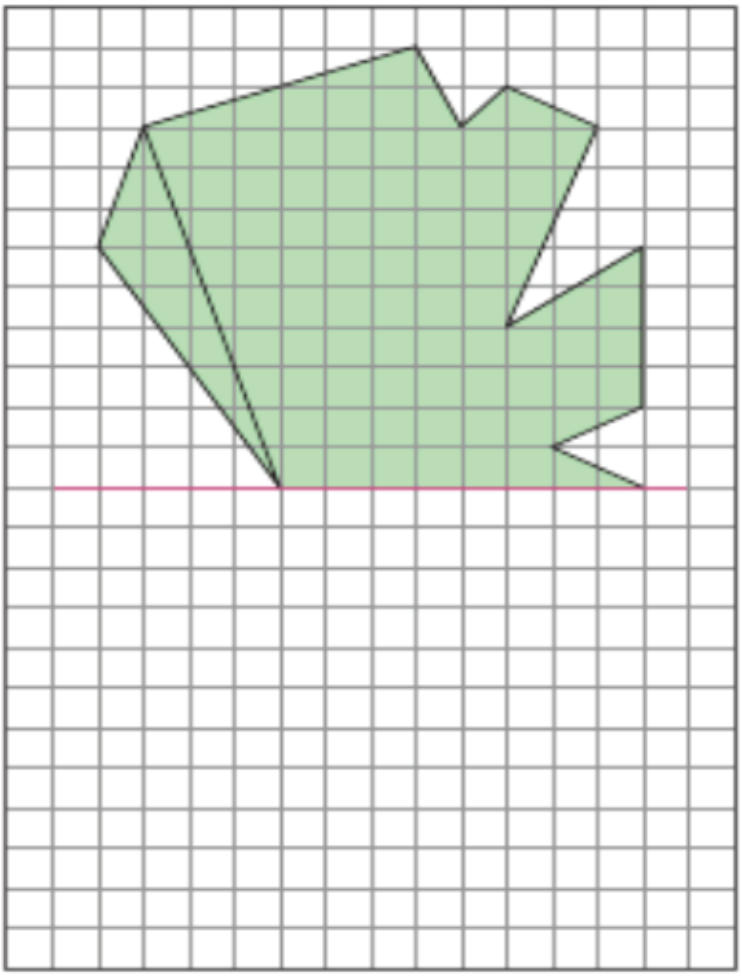

The figure below has been folded along a line of symmetry. Draw the missing half.

⑦ Each figure has been folded along a line of symmetry. Draw the missing half.

(a)

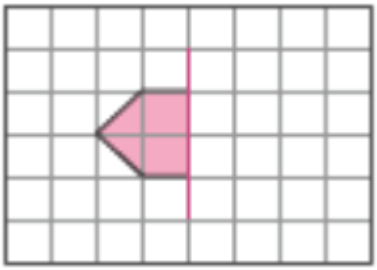

(b)

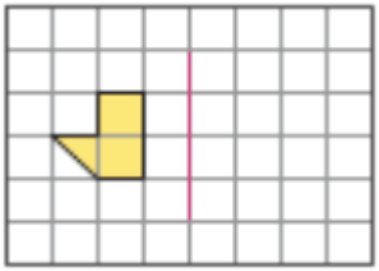

(c)

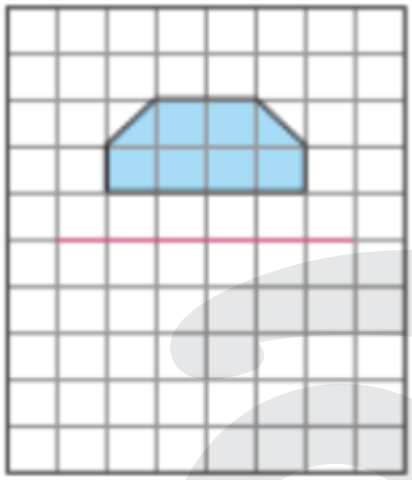

⑧

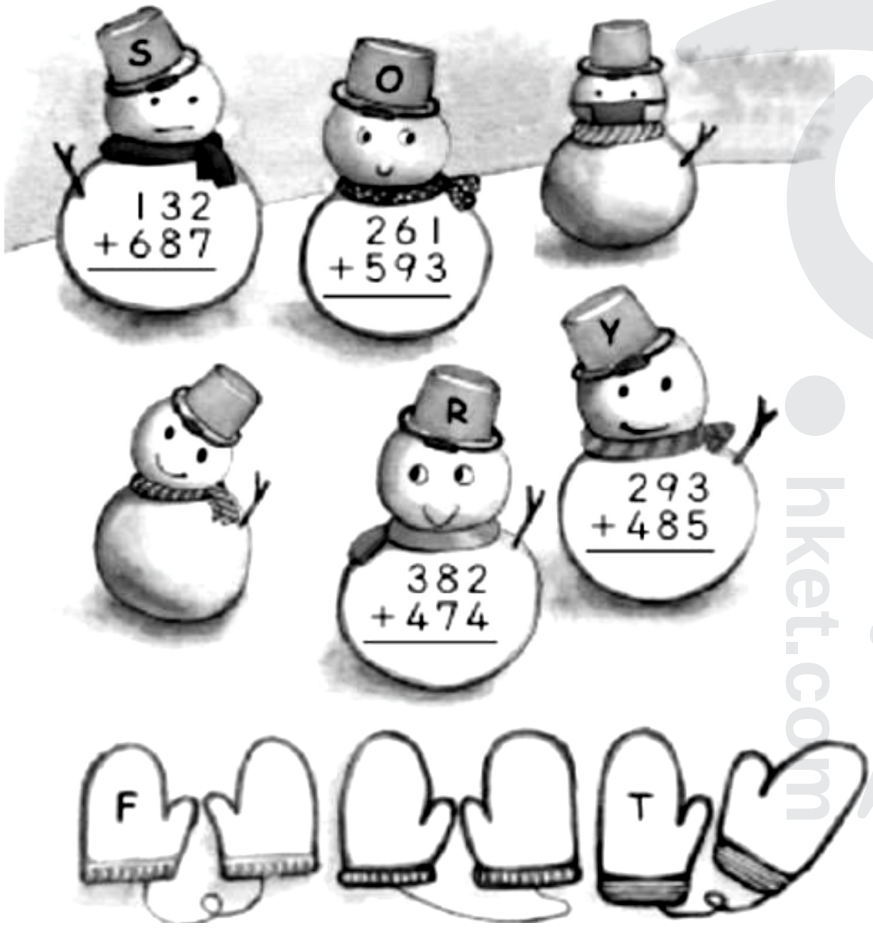

Solve each addition problem. Then write the letters in order in the blank spaces below, from the largest sum to the smallest.

* 版權歸 TOPick 及 Eye Level 所有。
I am the key.

* 答案請掃描 QR code。